




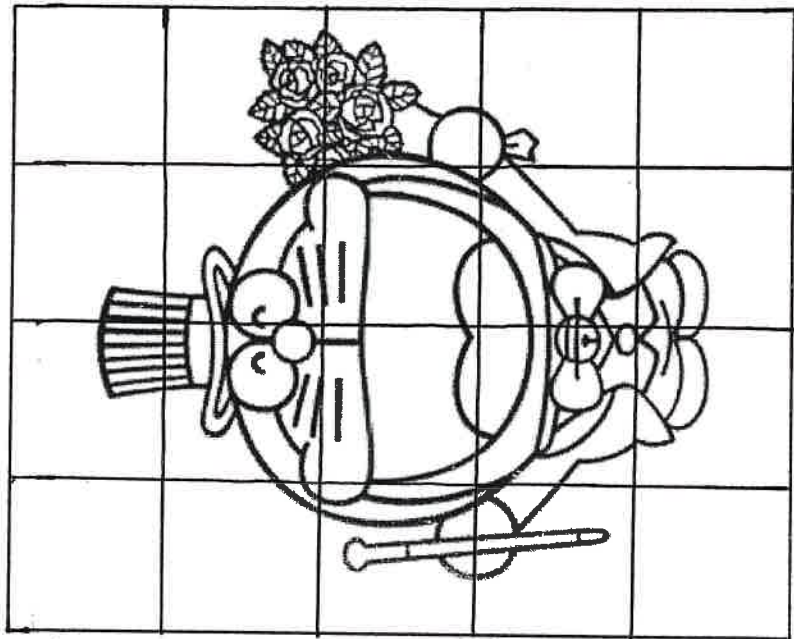
DIBUIX TÈCNIC


NOM:





GRUP:


**ÀREA DE
VISUAL I PLÀSTICA**


1.E.S.O.



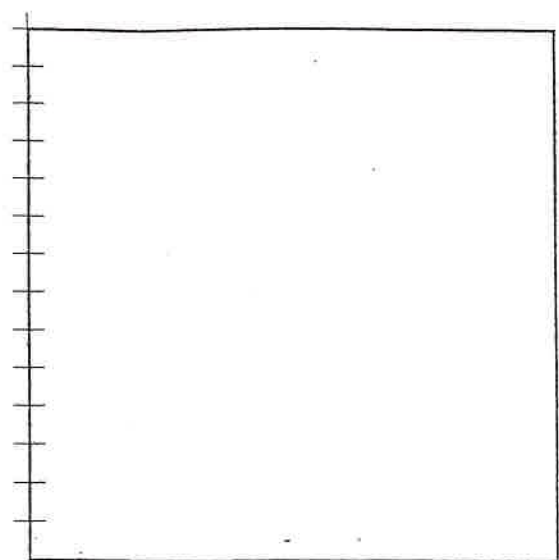




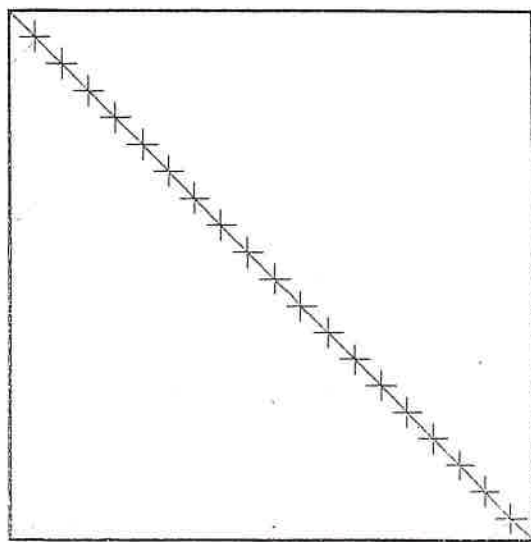




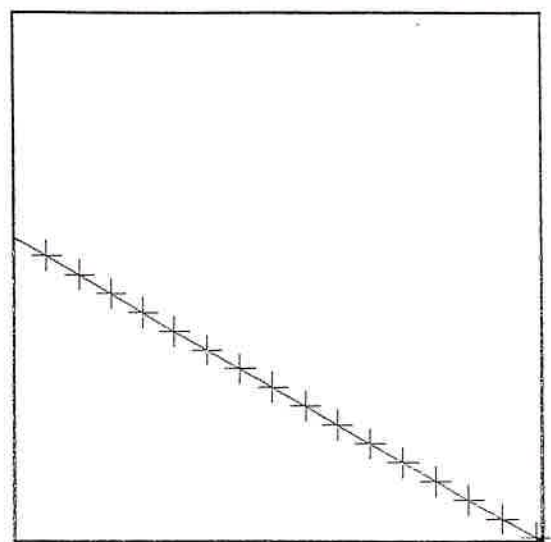
VERTICALS 90°



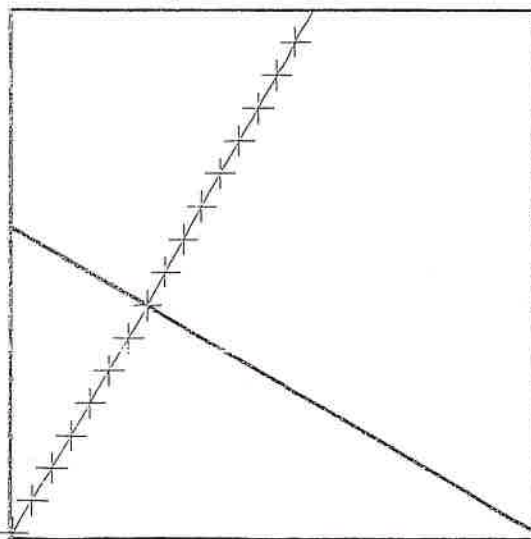
HORIZONTALS 0°



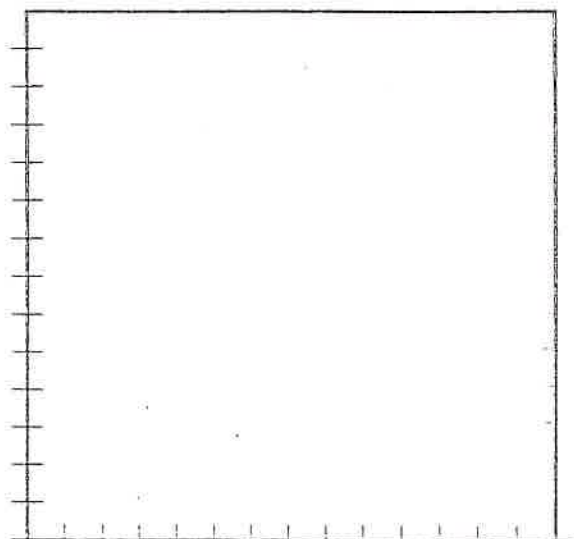
INCLINADES 45°



INCLINADES 60°





INCLINADES 120°




RETÍCULA 5X5

Cognom, Nom		Qualificació	
Curs	Data	Escala	
Designació: PARALLELES AMB ESCAIRES 1			







Exercicis Traçats fonamentals 1er ESO

1 Traça la mediatriu del segment AB



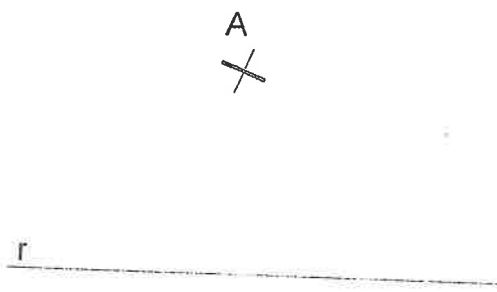
2 Traça la perpendicular a r pel punt A




3 Traça la perpendicular a r pel punt A




4 Traça la perpendicular a r pel punt A



5 Traça la mediatriu del segment determinat pels punts A i B



6 Traça la circumferència que passa per A, B i C

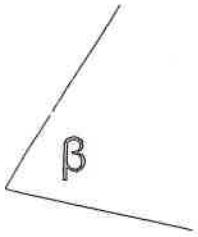
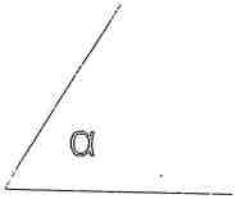


NOM i COGNOMS:

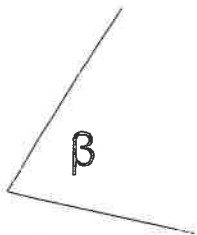
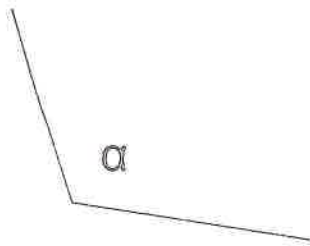
CURS: / /
DATA: / /

Exercicis Operacions amb angles 1er ESO

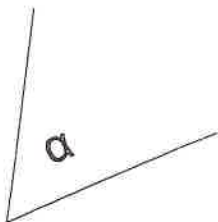
19 Suma els angles donats



20 Resta els angles donats

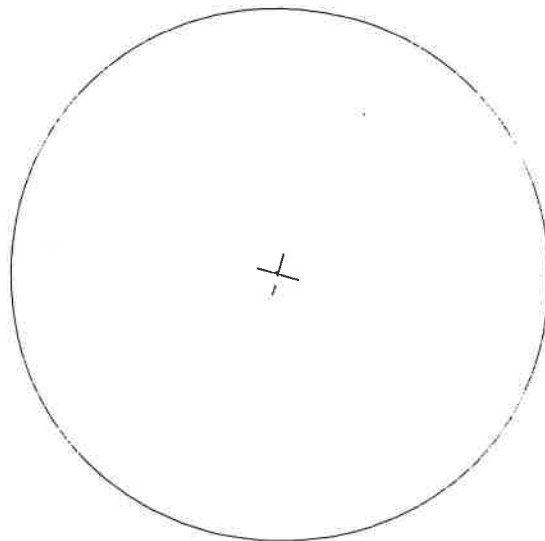


21 Multiplica l'angle α per tres

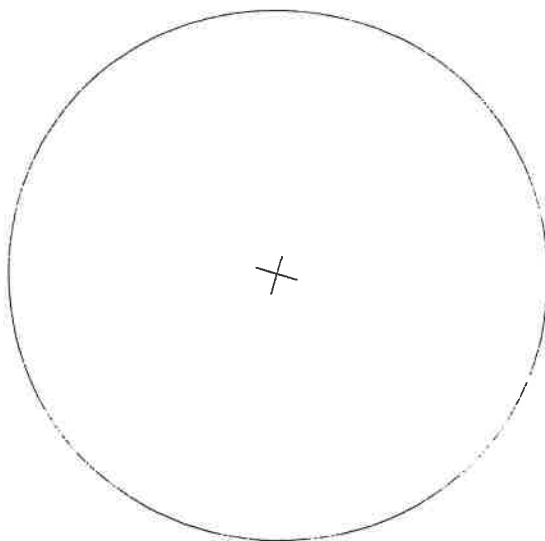


Exercicis La circumferència 1er ESO

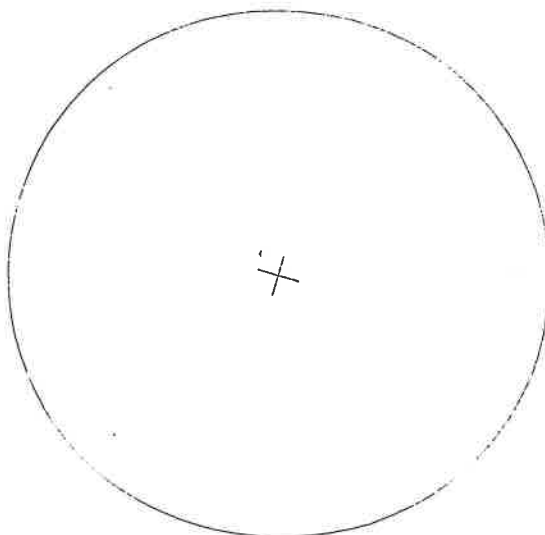
34 Divideix la circumferència en vuit parts iguals



35 Divideix la circumferència en dotze parts iguals



36 Divideix la circumferència en setze parts iguals





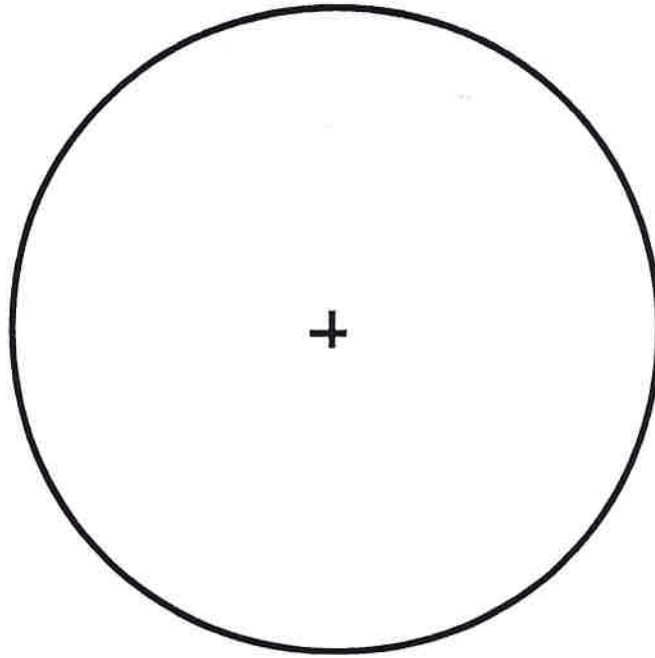
NOM i COGNOMS:

CURS:

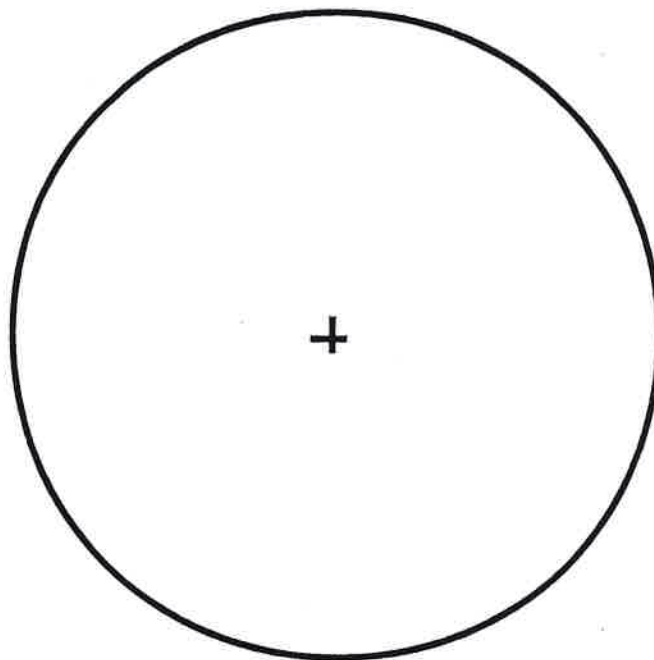
DATA: / /

Polígons regulars inscrits ESO Mètode particular i Mètode General


9. Dibuixa un dodecàgon




10. Dibuixa un heptàgon MÈTODE GENERAL




EXPERIÈNCIES SOBRE EL SISTEMA DIÈDRIC




ALÇAT



PERFIL



PLANTA



2. Les vistes principals d'un cos són l'alçat, la planta i el perfil. Posa en pràctica la teva capacitat espacial i, a partir de les dues vistes dibuixades, localitza la tercera vista, el perfil. Selecciona d'entre les sis possibilitats els perfils que serien vàlids per a la peça.

