POTS COMPLETAR AQUEST LABERINT DE SUMES I RESTES?

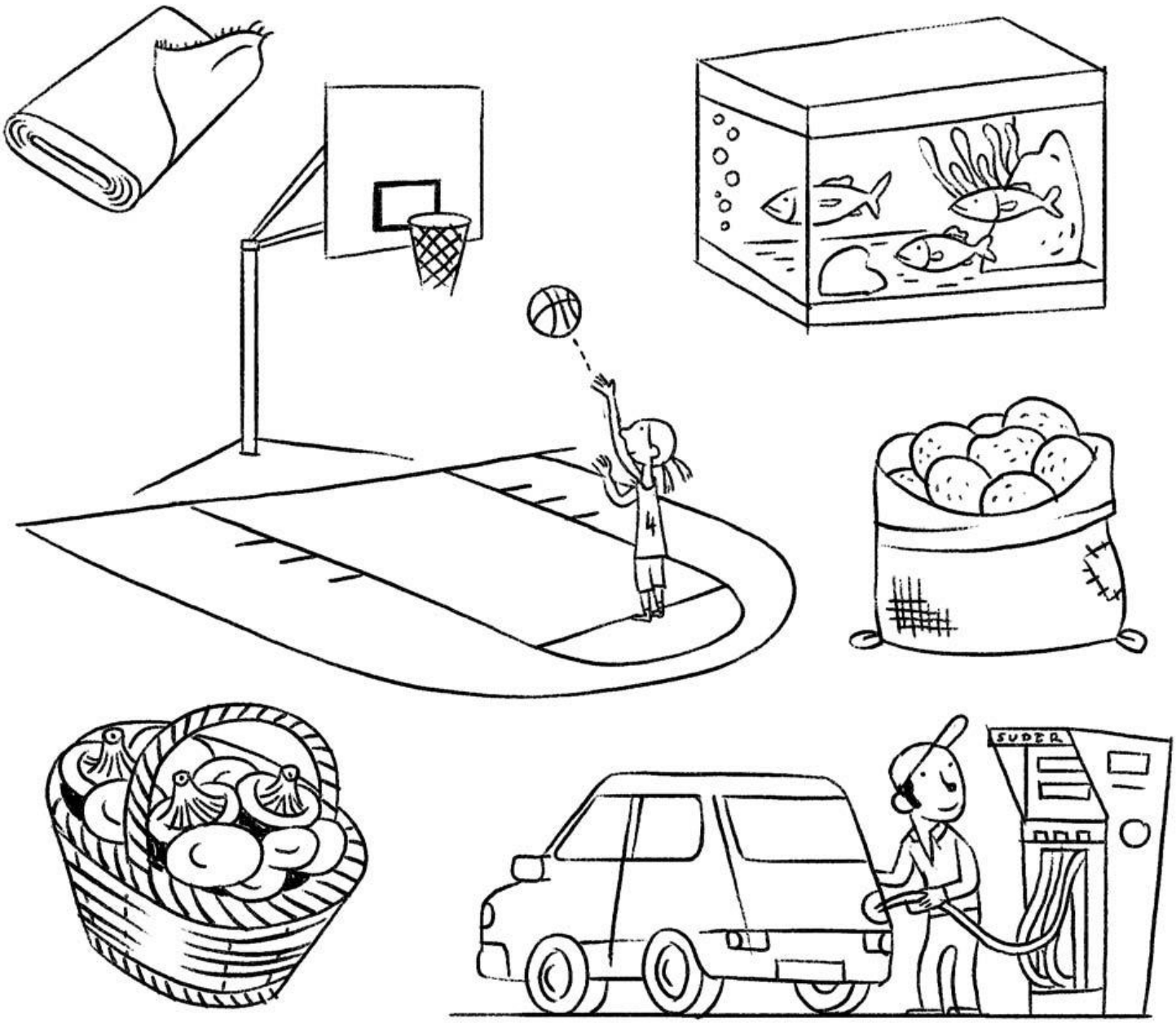

				4	-	2	=											
				+				-										
								1										
				=				=										
		-	7	=	2				+	8	=							
					+							-						
						+	6	=				6						
					=					-		=						
						-	5	=					-		=	5		
				-				+		=								
				1				3	-		=							
				=				=				+						
				8		9	-		=			5						
						-				+		=						
										5								
						=				=								
3	+	3	=										-	4	=			

PINTA SEGONS LES INDICACIONS:

BLAU ES MESUREN AMB METRES

VERMELL ES MESUREN AMB LITRES

GROC ES MESUREN AMB QUILOS

SUMA, RESTA I PINTA!

10 16 20 30

8 + 8

16 + 4

6 + 4

18 + 12

10 + 10

40 - 10

11 + 9

32 - 12

11 + 5

5 + 5

20 - 4

30 - 10

MATEMÀTIQUES (SETMANA 5 – 12 JUNY)

ESCRIU ELS NOMBRES QUE FALTEN:

	51				55				
			73						
							87		
									99

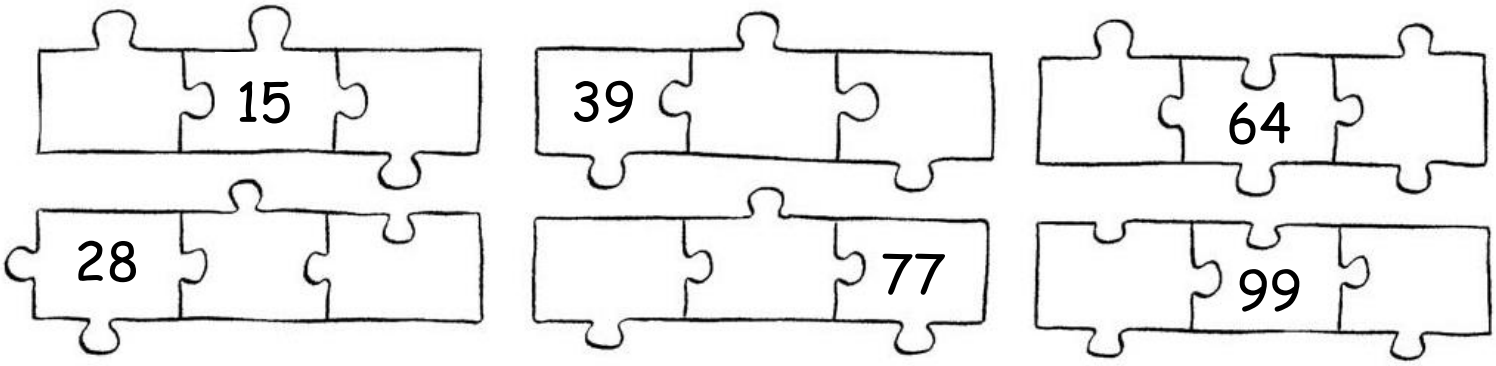

COMPLETA:

RELACIONA LES OPERACIONS QUE DONEN EL MATEIX RESULTAT.

20 + 10	41 + 8	38 +20	84 + 11	80 + 10

50 - 1	90 - 60	97 - 7	63 - 5	99 - 4

MATEMÀTIQUES (SETMANA 5 – 12 JUNY)

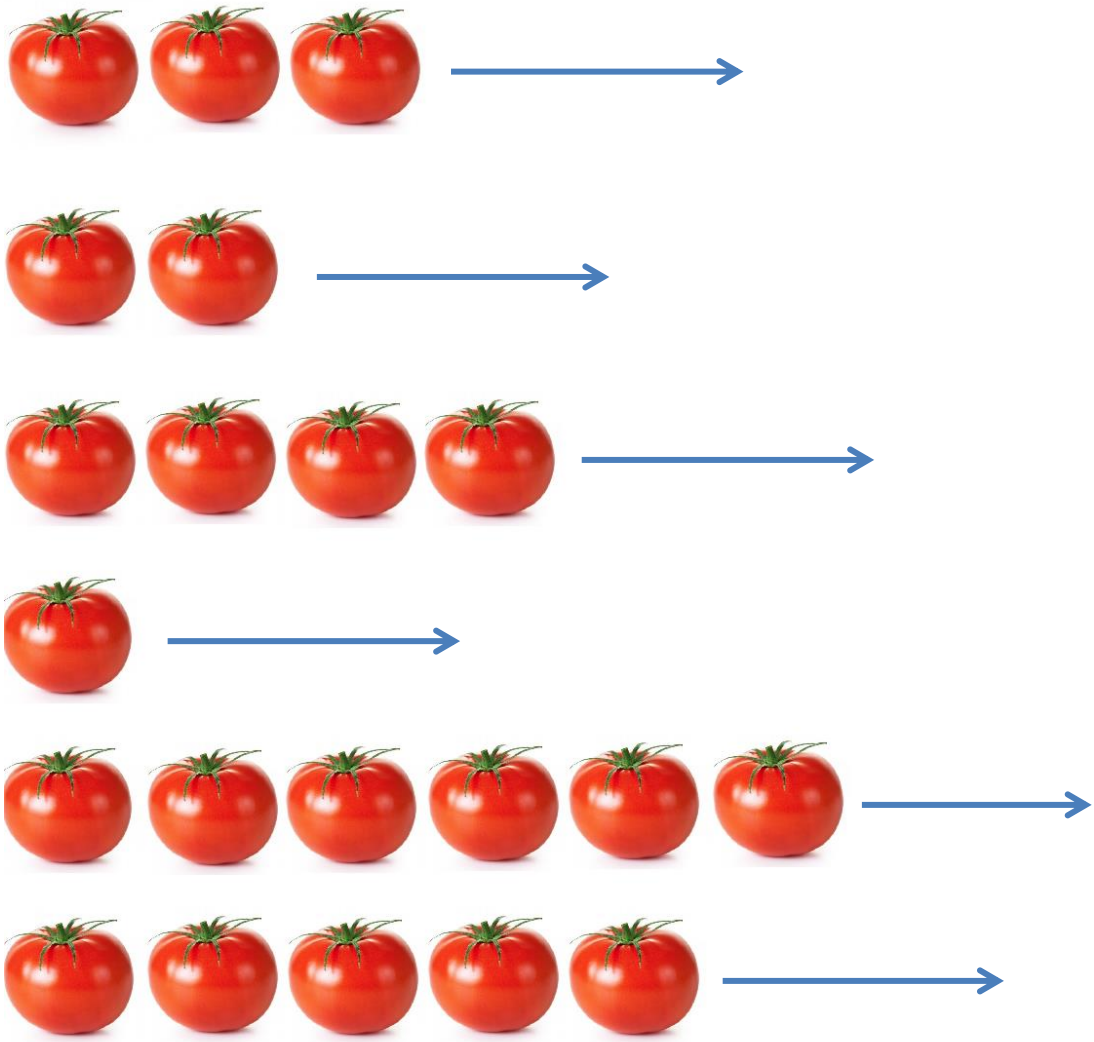

ESCRIU EL NÚMERO QUE CORRESPON AL DOBLE DE CADA QUANTITAT DE TOMÀQUETS:

QUANTS TROSSOS FAN LA MEITAT DE CADA PIZZA?

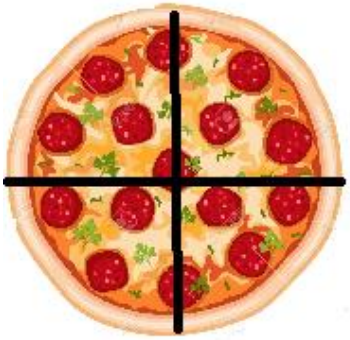

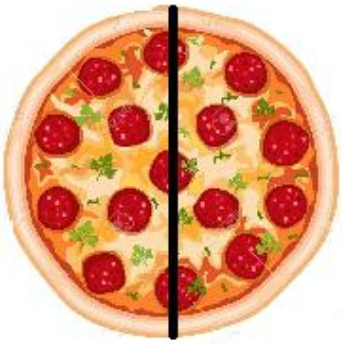

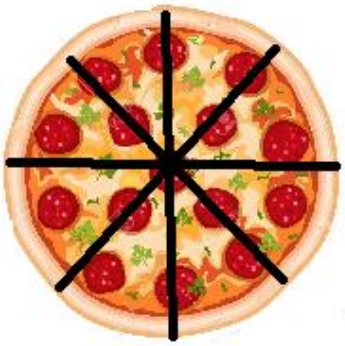

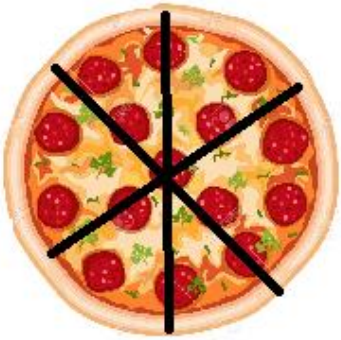

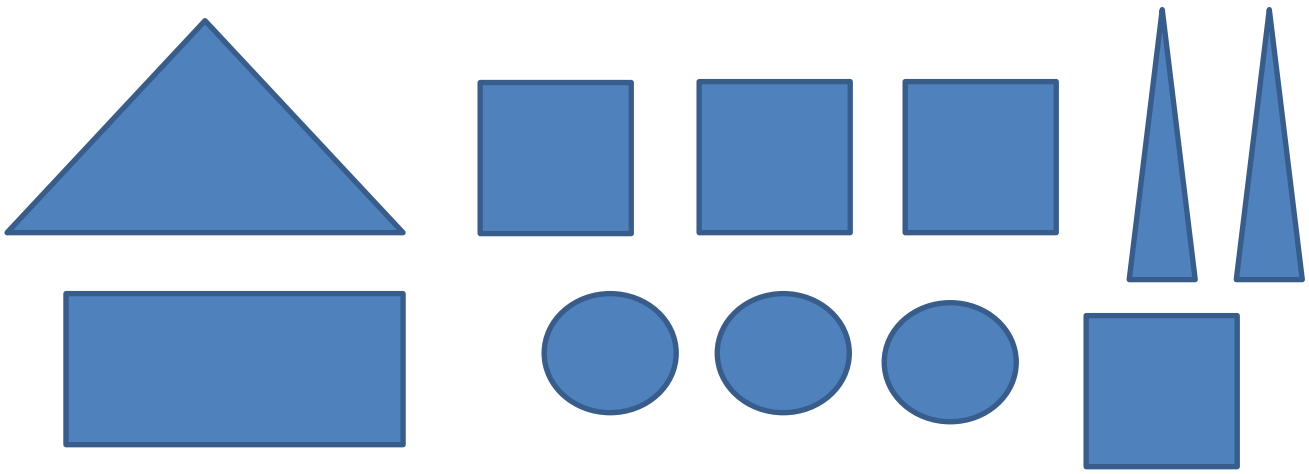

POTS CONSTRUIR UN COHET AMB LES FIGURES GEOMÈTRIQUES QUE TENS A SOTA? DESPRÉS EL POTS PINTAR.

QUINES FIGURES GEOMÈTRIQUES HAS UTILITZAT?