VINE A CALCULAR AMB MI

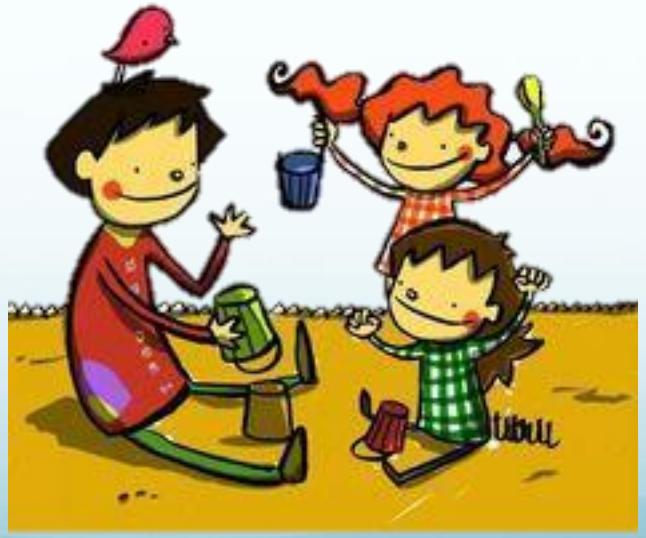

RECORDEU!!!

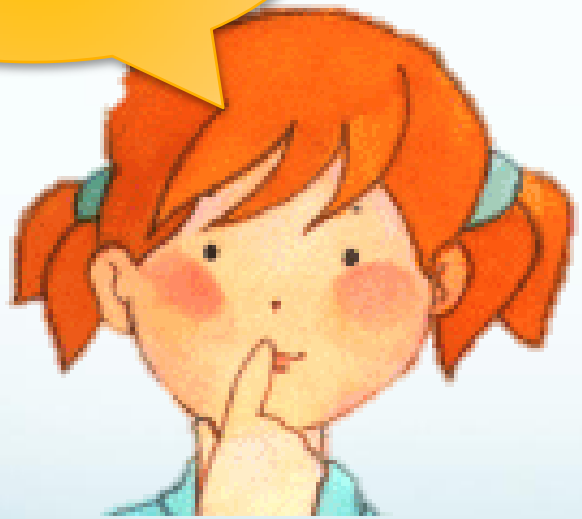

QUINES ACTIVITATS PODEM FER???

MMM…
APP BMATH

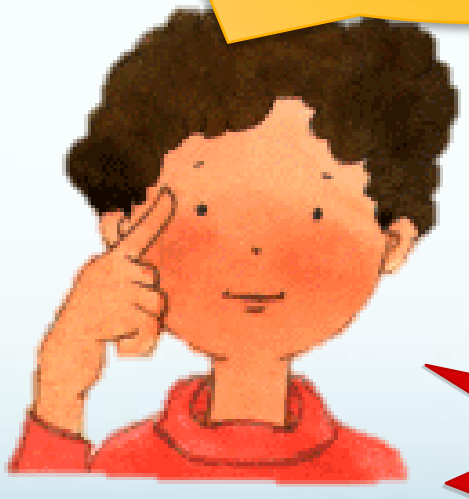

MIRAR LA WEB DE L'ESCOLA

ENVIEU UNA FOTO SETMANAL

NOM: DATA:

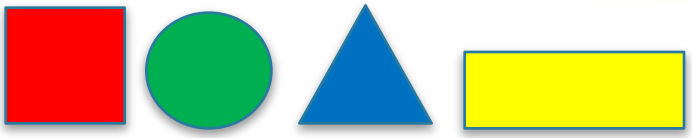

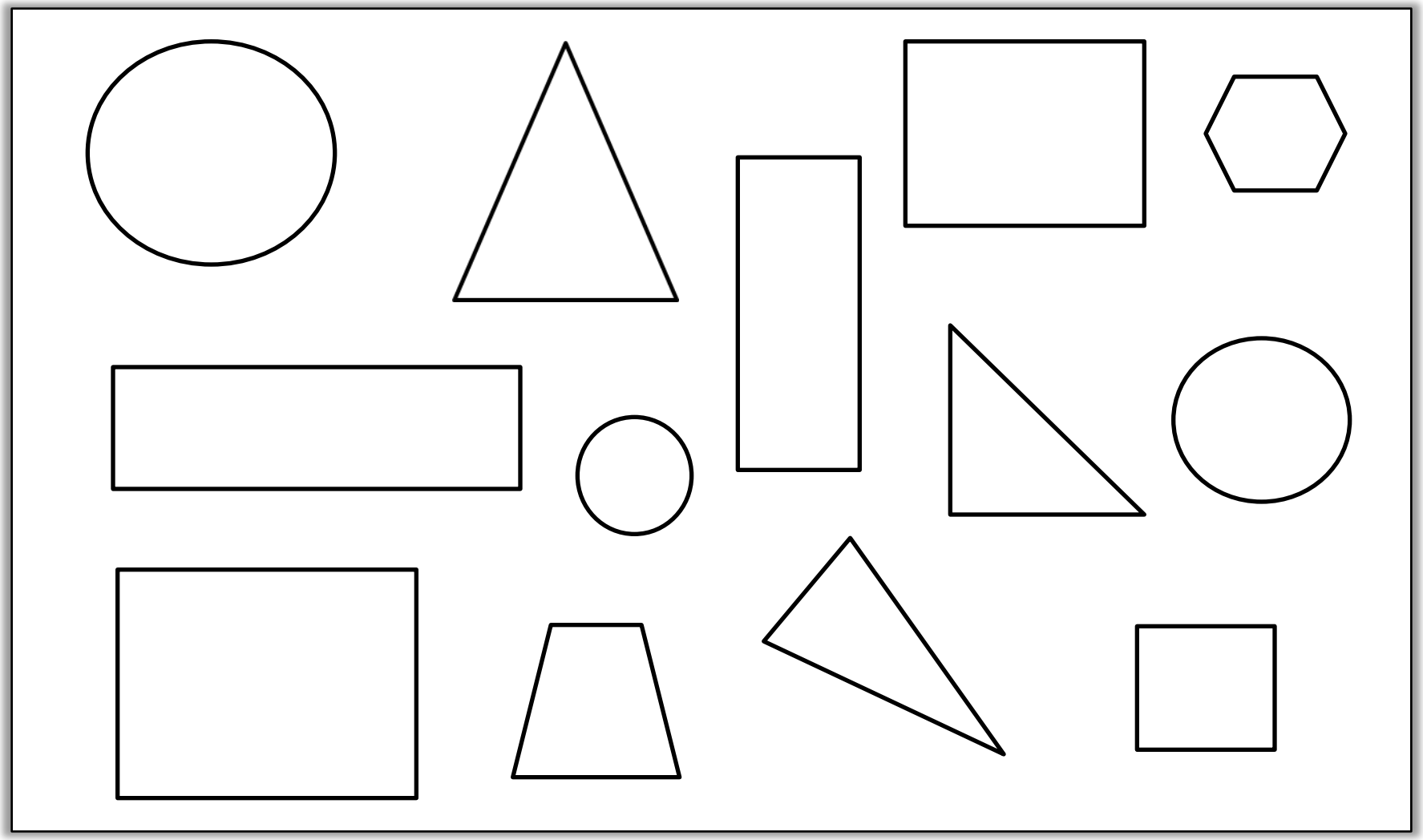

PINTA LES FIGURES GEOMÈTRIQUES SEGONS EL MODEL:

NOM: DATA:

PINTA TANTS DIBUIXOS COM INDICA EL NOMBRE

1	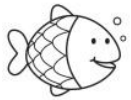	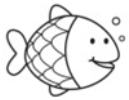	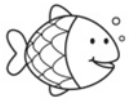	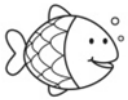	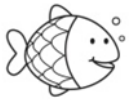	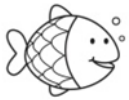
3	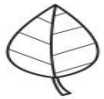	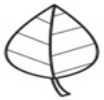	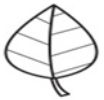	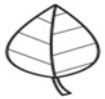	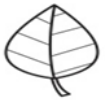	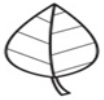
2	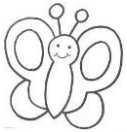	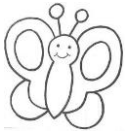	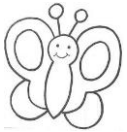	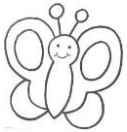	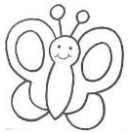	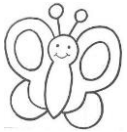
5	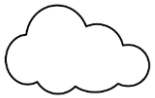	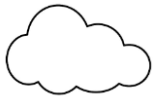	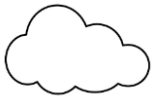	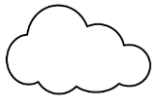	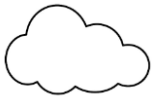	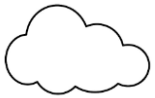
4	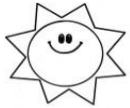	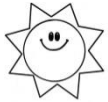	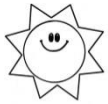	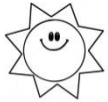	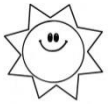	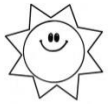
6	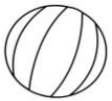	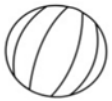	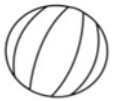	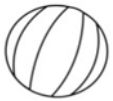	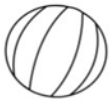	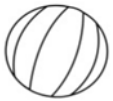

NOM: DATA:

PINTA TANTS DIBUIXOS COM INDICA EL NOMBRE

5										
9										
7										
6										
8										
10										

NOM: DATA:

SUMEM

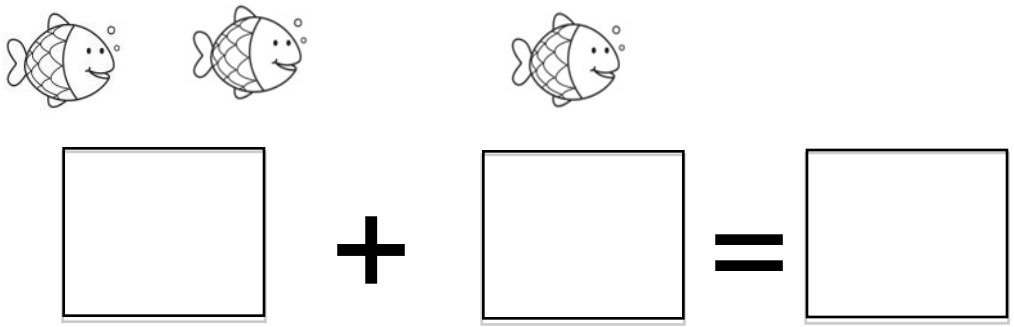

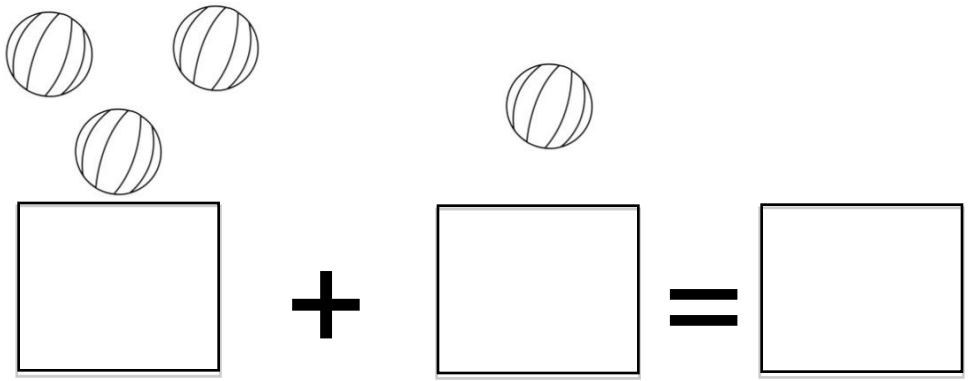

QUANTS PEIXETS HI HA? _____

QUANTES PILOTES HI HA? _____

NOM: DATA:

SUMEM

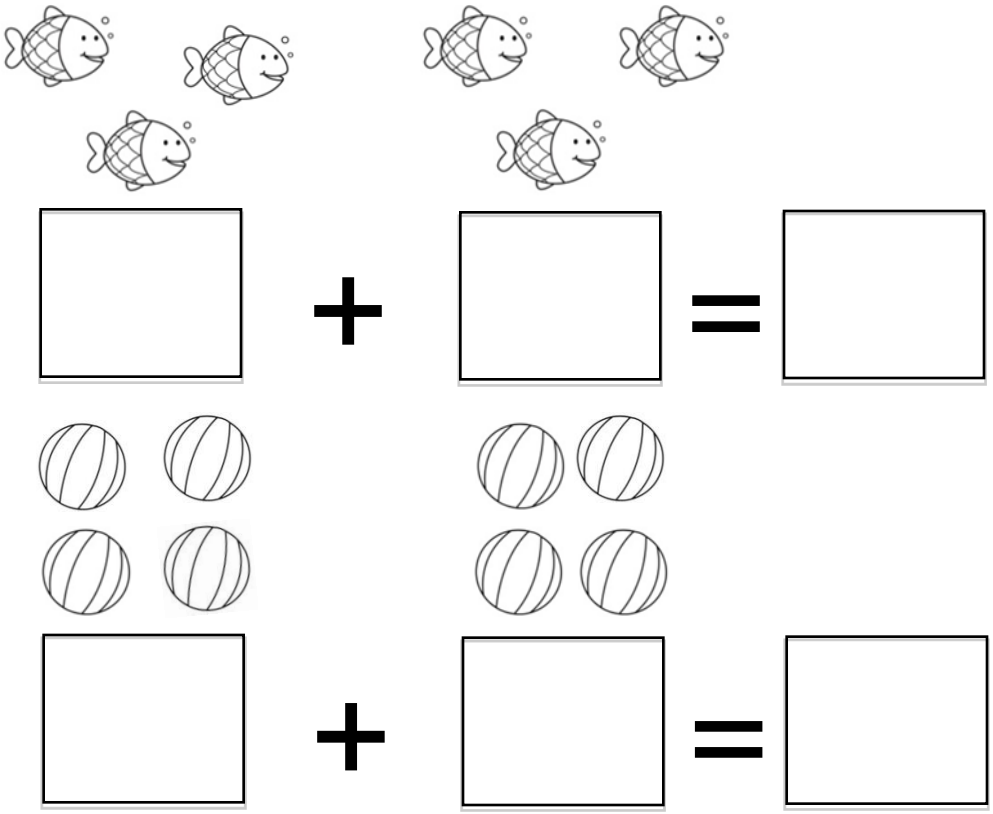

QUANTES PILOTES HI HA? _____

QUANTS PEIXETS HI HA? _____

NOM:

DATA:

QUANTS N'HI HA ?

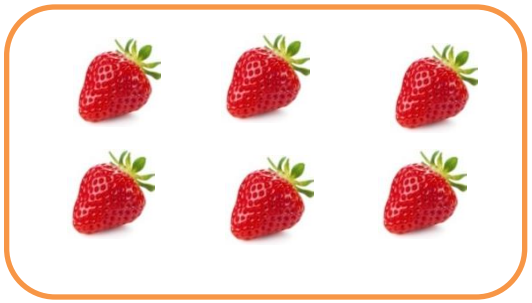

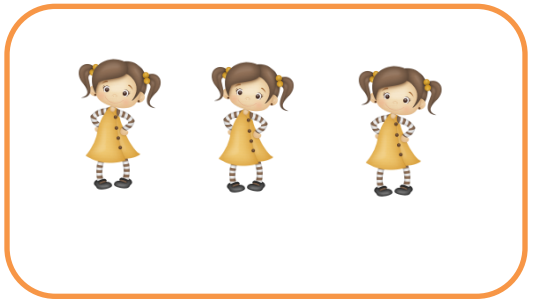

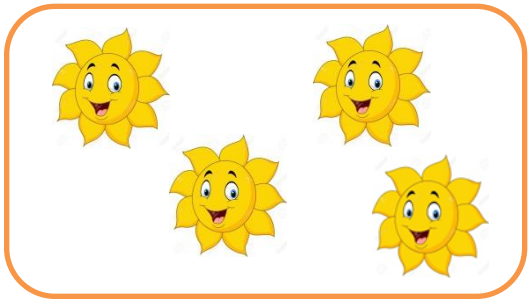

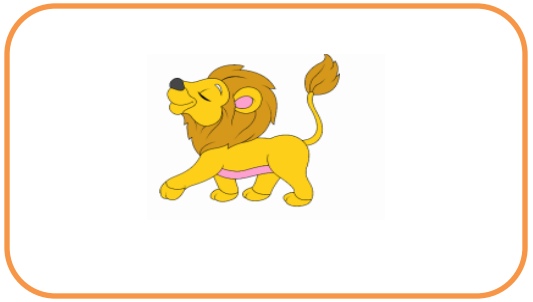

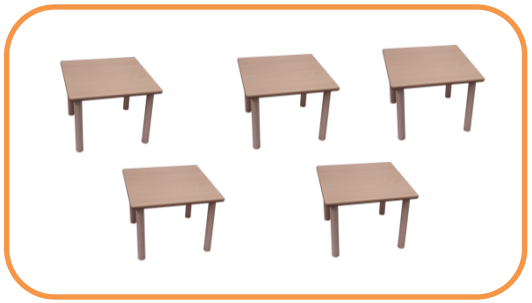

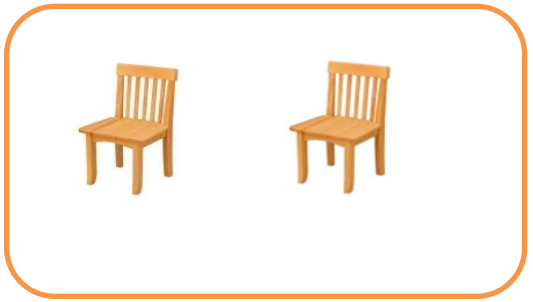

NOM:

DATA:

QUANTS N'HI HA ?

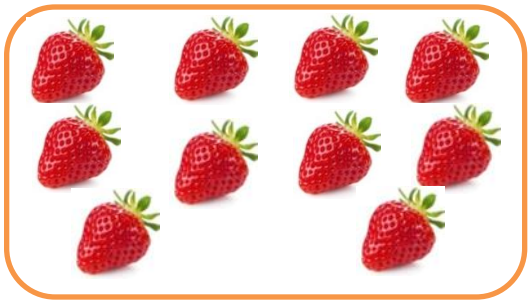

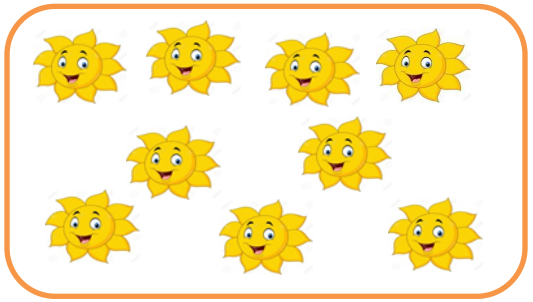

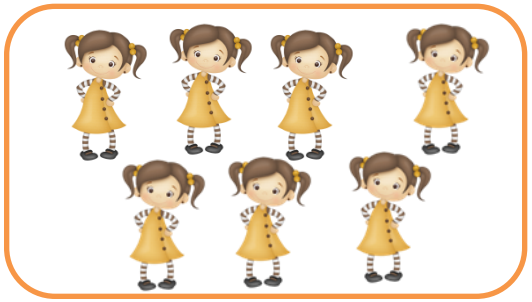

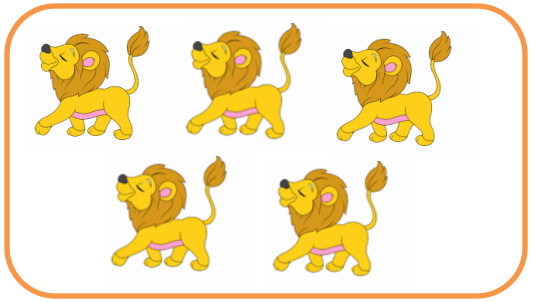

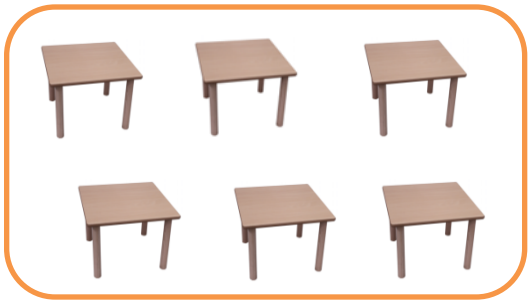

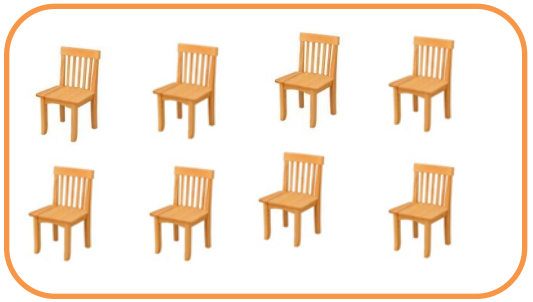

NOM: DATA:

FES LES SUMES I LES RESTES I PINTA EL DIBUIX SEGONS EL RESULTAT

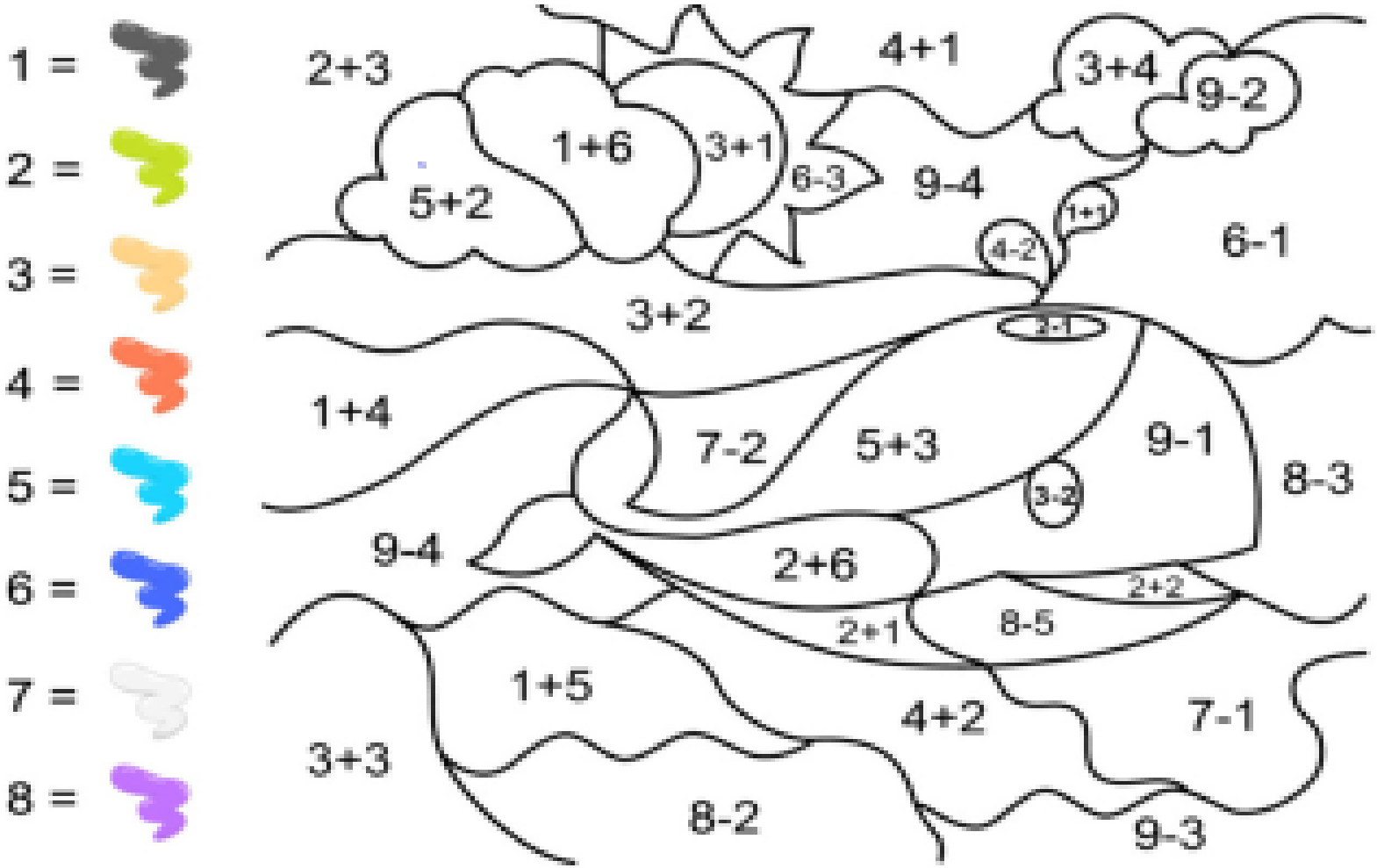

FINS AQUÍ LES TASQUES. ESPEREM QUE GAUDIU MOLT DE LES MATES!!!

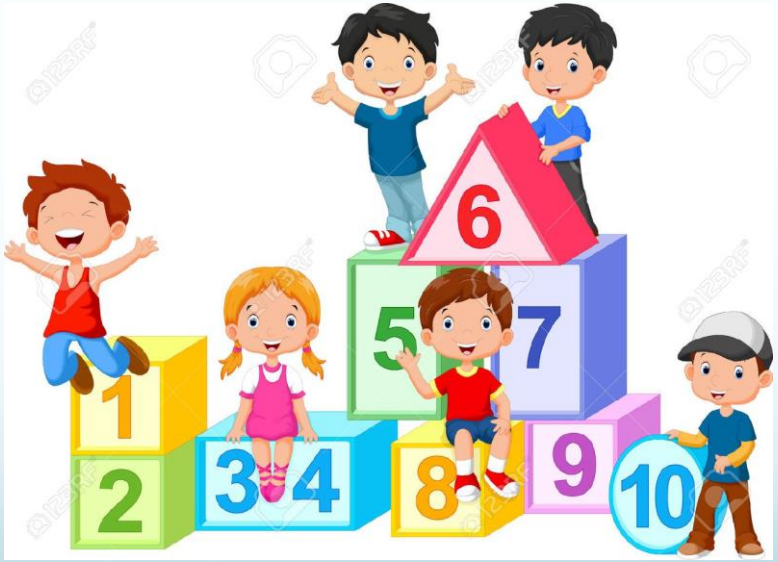