Nom: ..... Data: .....

Operacions amb cucs

FITXA 2

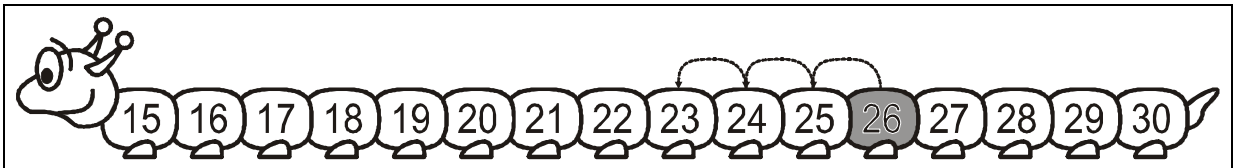

Completa les restes fent servir el cuc de dalt.

26 - 3 = ...

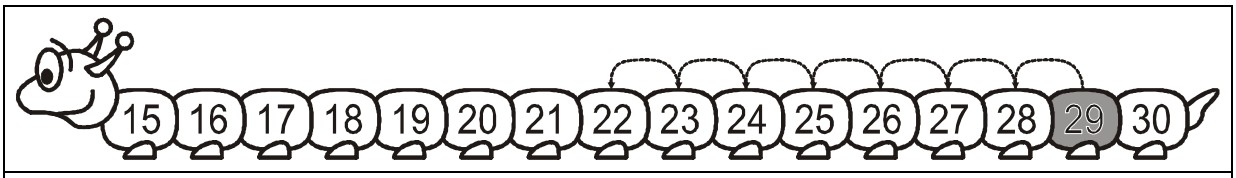

29 - 7 = ...

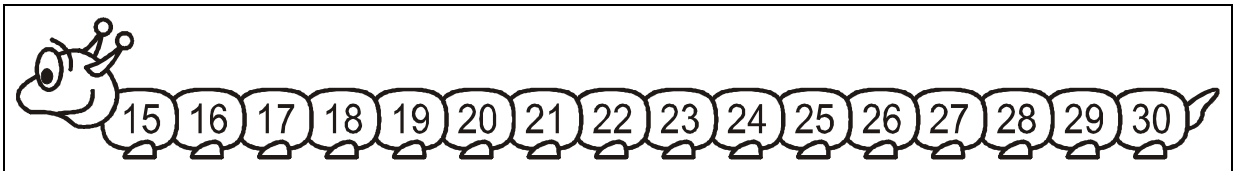

25 - 5 = ...

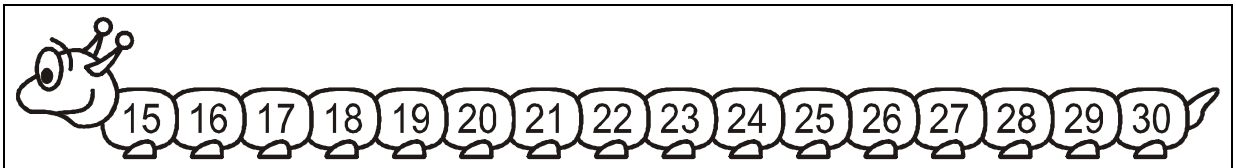

20 - 2 = ...

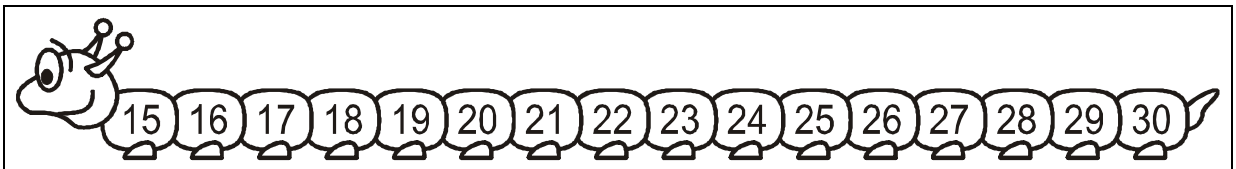

21 - 3 = ...