1.

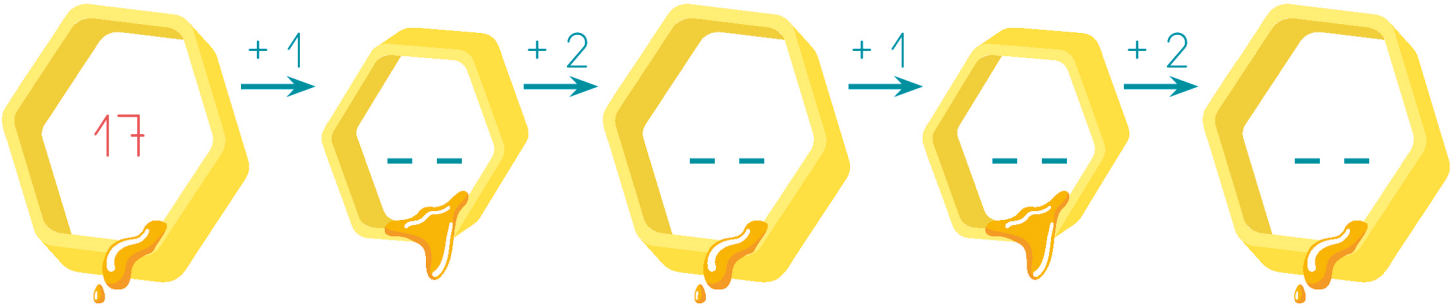

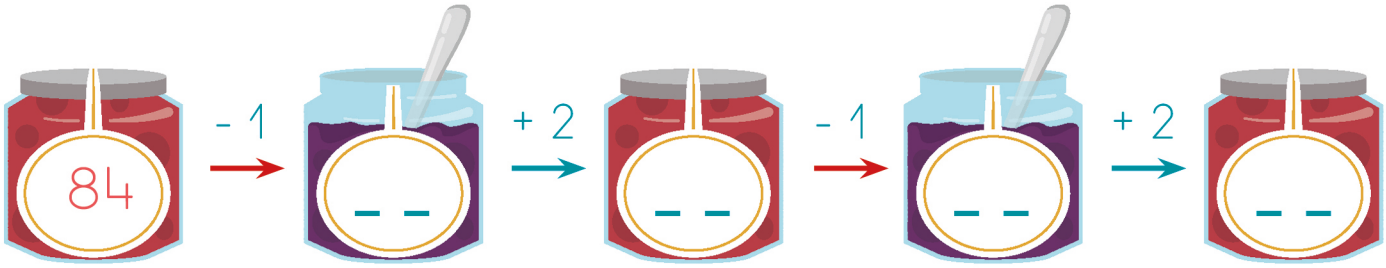

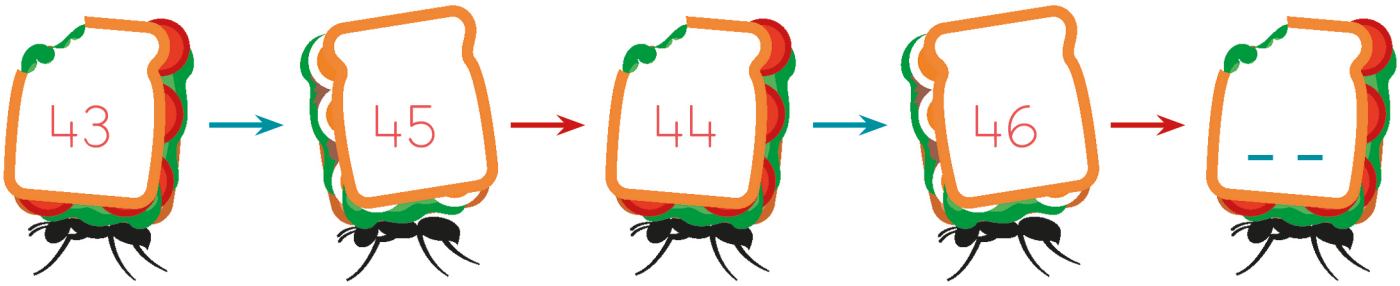

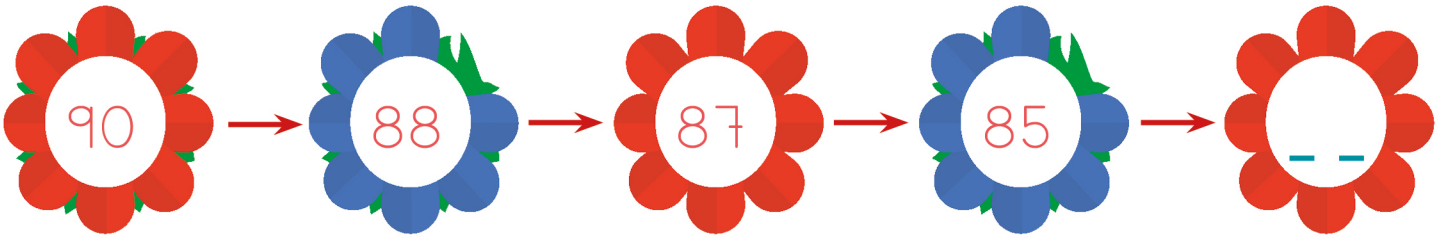

Omple els buits.

Data:

2.

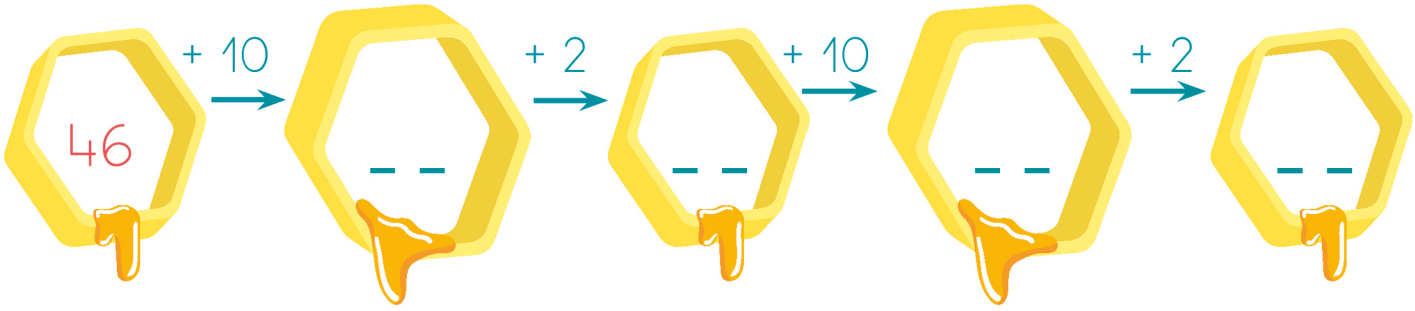

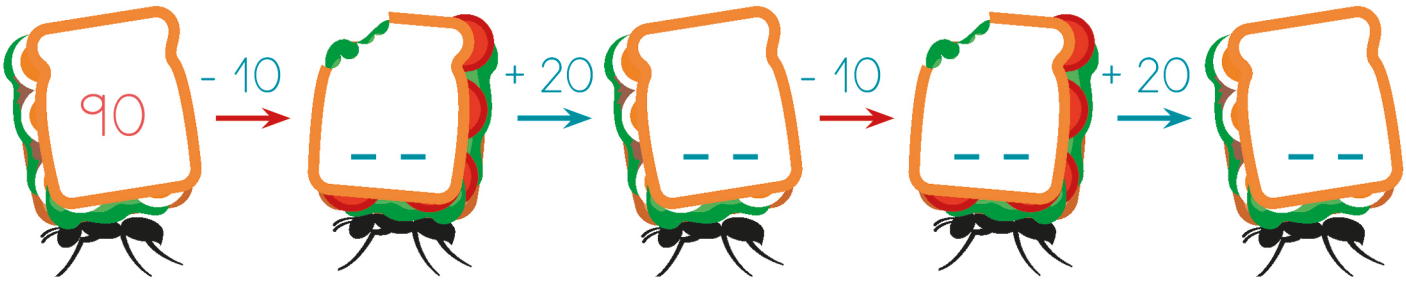

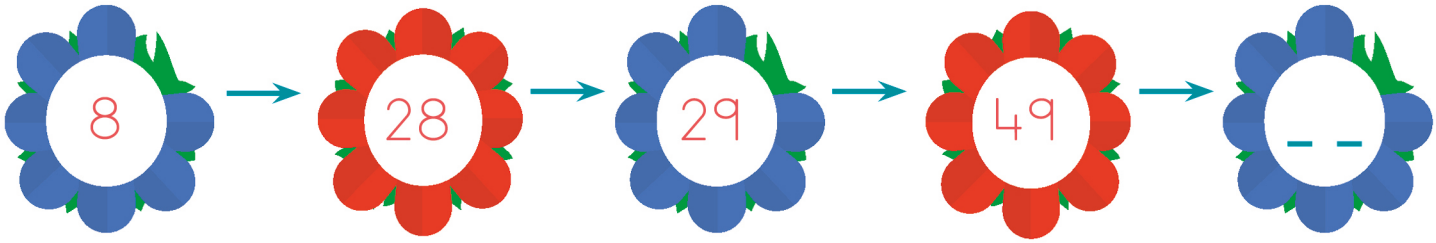

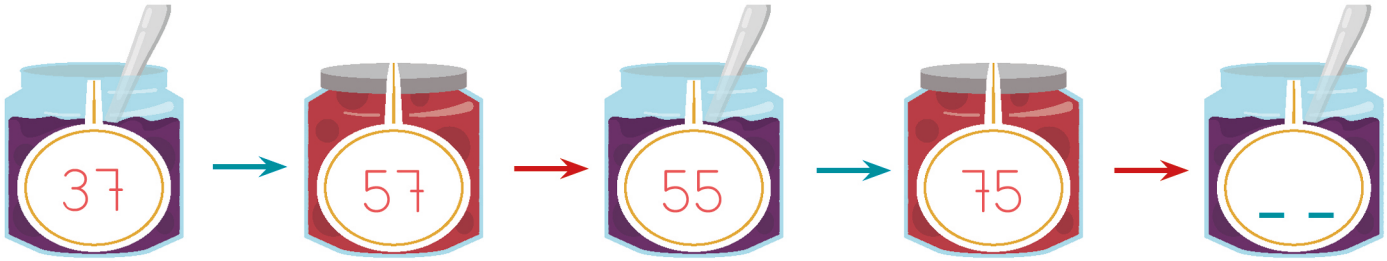

Omple els buits.